NOVEMBER ASSIGNMENT [2025-26]	
SUBJECT:- G.K	GRADE:- 2
CH- :7 TILES	
NAME:- _____	

Q 1.

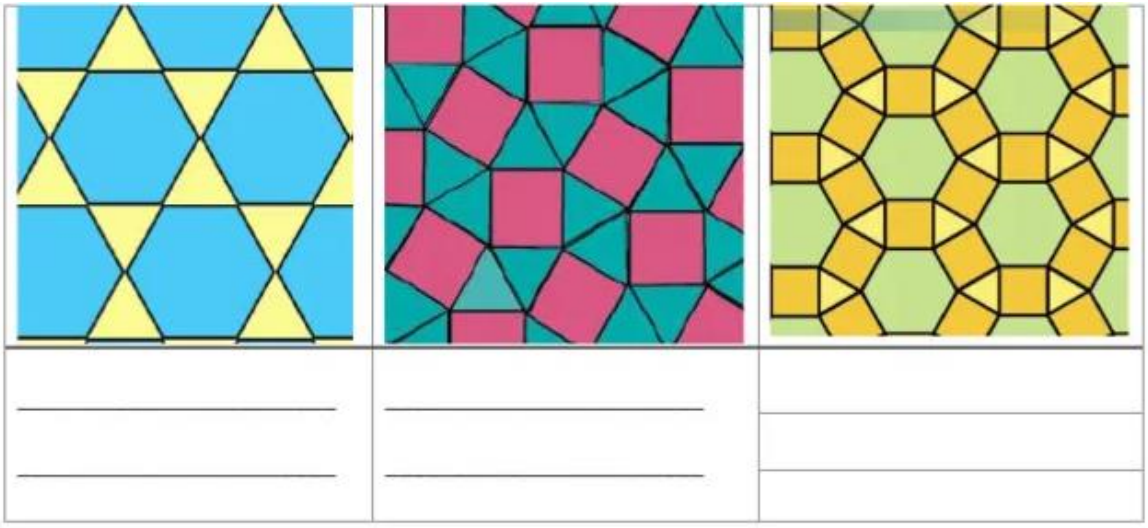

Identify the shapes used in making pattern of Tiles:

Q 2.

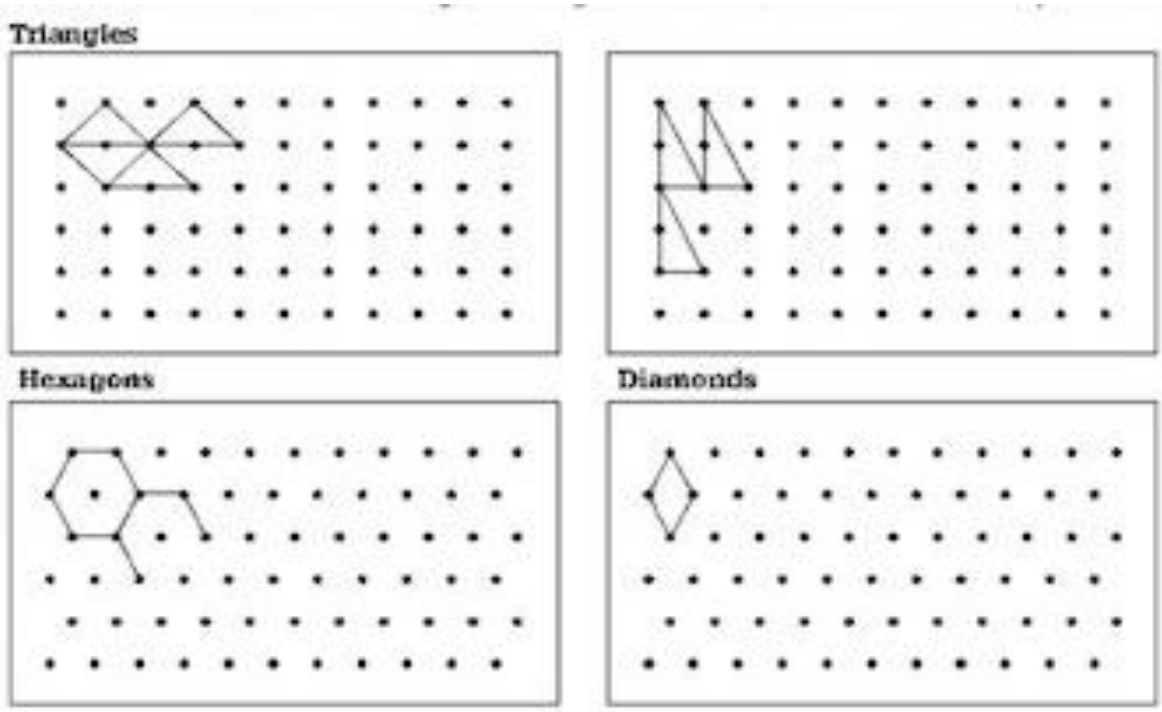

Follow the pattern and complete the tiles.